


# Fruit Salad


Write down the answers in the circles.




10 strawberries + 4 strawberries =




6 plums + 5 plums =




12 apples + 5 apples =




5 bananas + 8 bananas =




5 bunches of grapes + 10 bunches of grapes =




6 pineapples + 8 pineapples =



10 cans of pears + 6 cans of pears =



12 oranges + 2 oranges =



6 bowls of fruit salad + 3 bowls of fruit salad =